Dino Addition

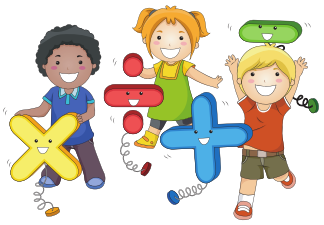

Directions: Count each color dinosaur. Use the equation to add them together to find the sum.

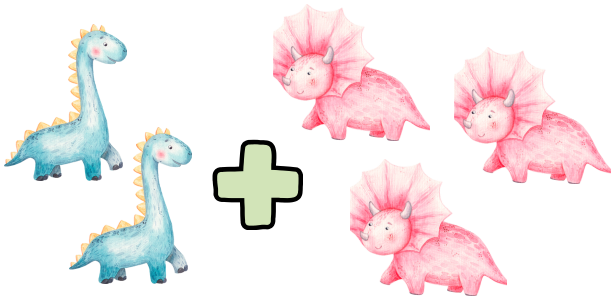

2 + 3 = 5

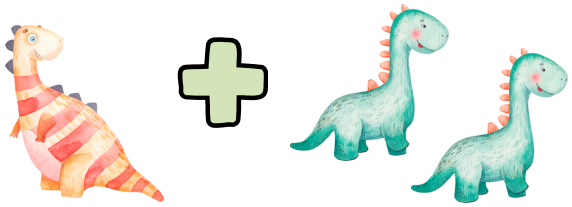

+ =

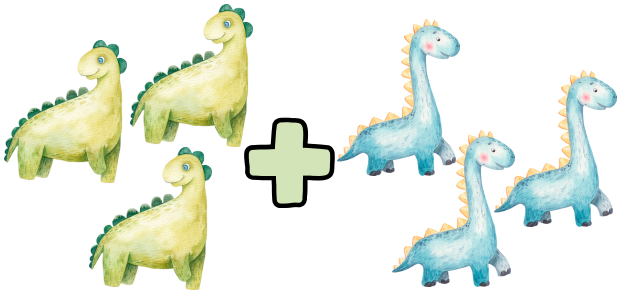

+ =

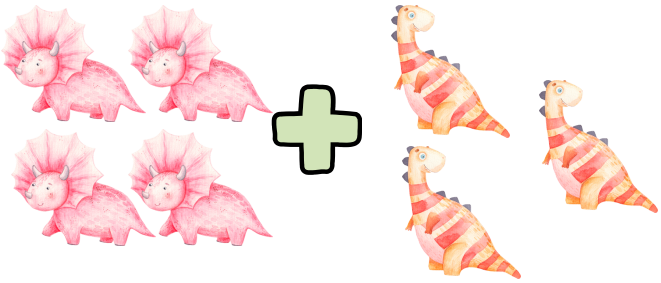

+ =

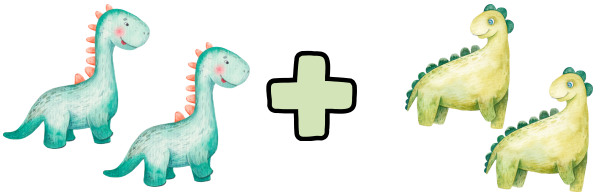

+ =