ADDITION TO 15

Count the pictures. Add and write the correct sum in the box.

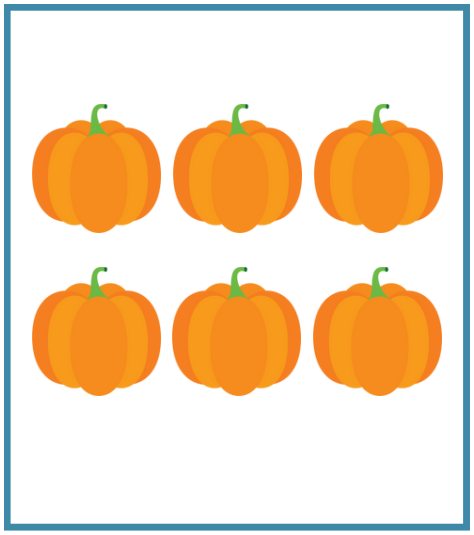

+

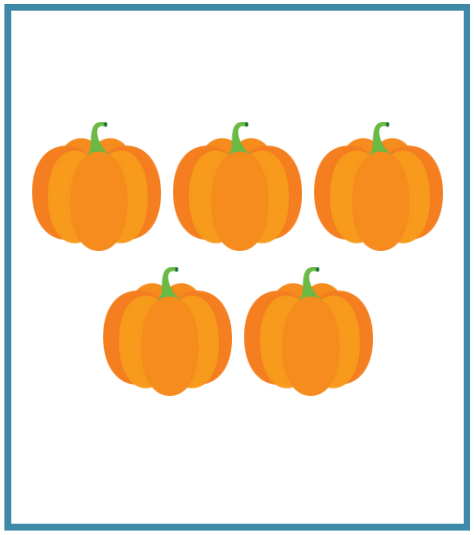

= ☐

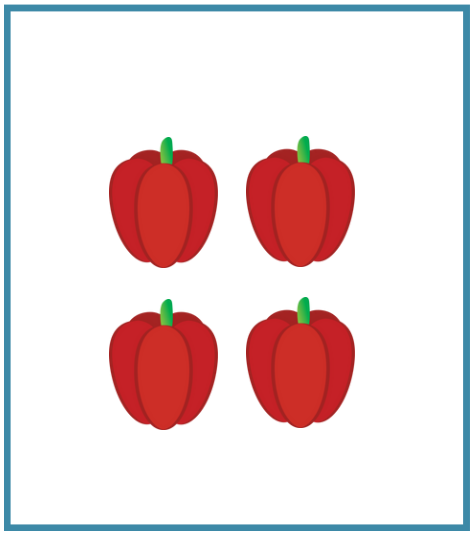

+

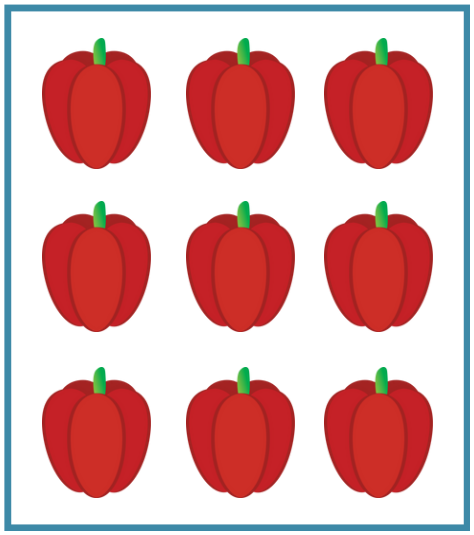

= ☐

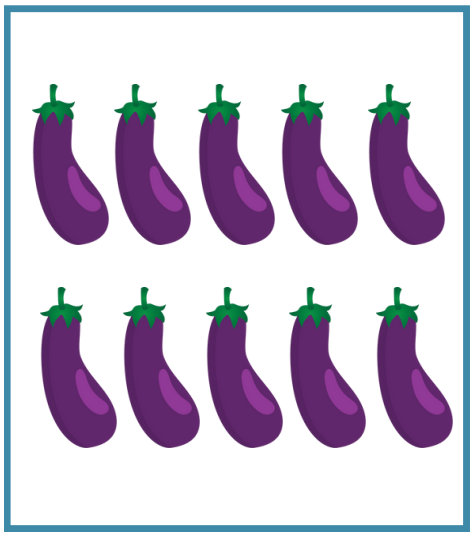

+

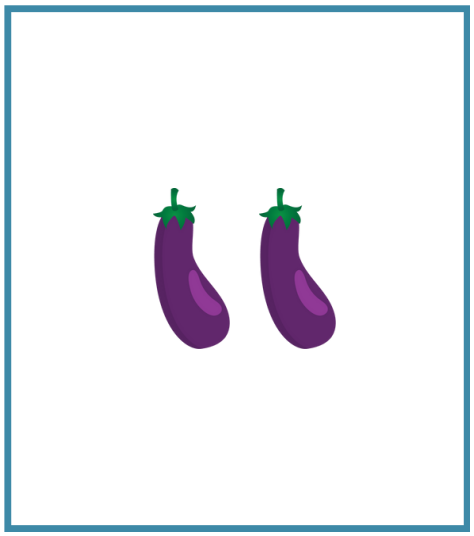

= ☐

More worksheets at www.gkphase.in