ADDITION TO 5

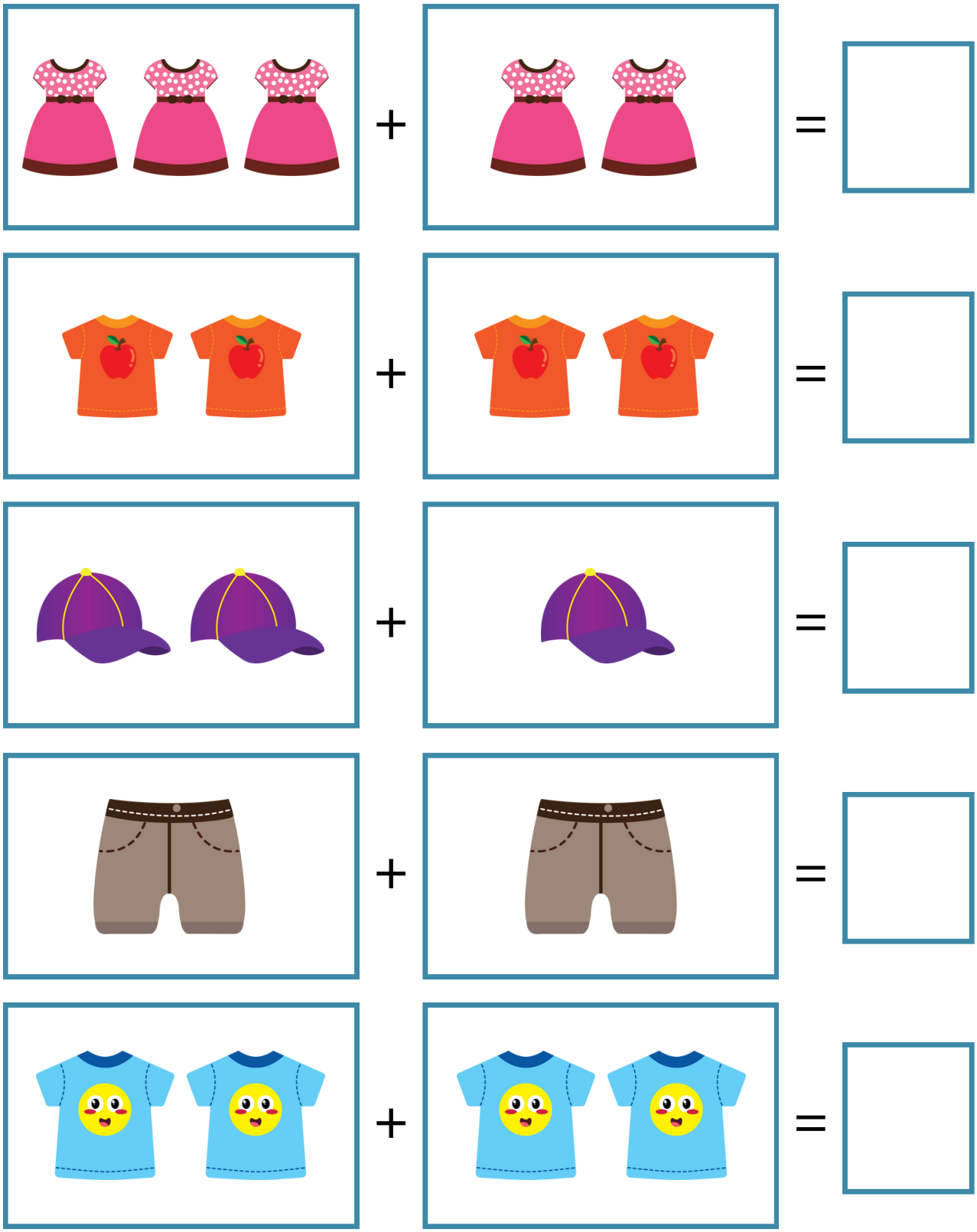

Count the pictures. Add and write the correct sum in the box.